Looking For Another Greenhouse Gas: Methane

Lesson by Judy D'Amore, Marine Science Centers
Port Townsend and Poulsbo, Washington.

Adapted, with permission from the Climate Protection Institute. The original activity, "Human Activity and Methane Production," appears in *Global Warming Activities for High School Students*, by Dorothy Rosenthal and Richard Golden, Climate Protection Institute, Oakland, CA, 1991.

Key Concepts

1. Production of methane, a greenhouse gas, can be linked directly to human activity.
2. The level of methane in the atmosphere is increasing rapidly.

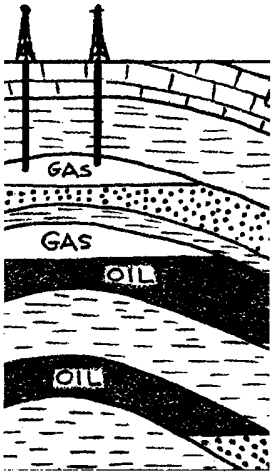

Background

Methane (CH_4) is a simple hydrocarbon, meaning it is a compound of hydrogen and carbon. Its present concentration in the atmosphere is only 1.68 parts per million, but is increasing at a high rate. This is cause for concern since methane is an extremely efficient absorber of infra-red radiation. In the next 30 years the concentration of methane in the atmosphere is expected to double. If this happens, the combined warming effect of methane and other trace greenhouse gases will equal that of carbon dioxide.

Analysis of air bubbles trapped in polar ice packs has shown that methane concentration in the atmosphere held steady for the last 10,000 years, but began to rise about 300 years ago. Its rate of increase has escalated over the past 100 years and now stands at 1% per year, greater than the annual increase of carbon dioxide (0.4%).

There is no clear consensus among scientists about why the concentration of methane is rising so rapidly. Much of it comes from the breakdown of plant material in the absence of oxygen, as in swamps, and the guts of termites and cattle. However, much methane is also produced through certain human activities which have increased as human population has grown.

Materials

For each student:

- "Looking For Another Greenhouse Gas: Methane" student activity pages
- graph paper (unless you ask students to provide their own)

FOR SEA—Institute of Marine Science ©2000 J. A. Kolb

Teaching Hints

"Looking for Another Greenhouse Gas: Methane" introduces your students to sources of methane gas in the atmosphere and to changes in atmospheric methane concentrations over time.

Distribute copies of the student worksheet and allow students time to go through the questions and graphing activities either individually or in groups.

Problem 5, the graphing exercise, may require some guidance. Students may not have had experience with the use of two vertical axes on a graph. You may need to model drawing and interpreting such a graph. Also call attention to the irregular intervals between the data points provided. Caution them that the X-axis should still be laid out in regular intervals (50-year intervals, for example). For best resolution, have students number the Y-axes to include only the range of values which show up in the data, rather than beginning the scale at zero.

When students have completed the exercise, allow time for a discussion of the answers.

Key Words

deforestation - clear of forest or trees

methane - a colorless, odorless, flammable gas, CH_4; natural gas

Answer Key

1 a. Methane, especially because it is a gas, can readily escape if there are leaks in drilling and transportation apparatus. It may also escape in our homes as stoves are turned on and off.

b. Escaped methane goes into the atmosphere.

2. Increased human population → need for agricultural land area → deforestation → broken wood, dead roots → increased termite population → wood-digesting microorganisms → methane as a digestive waste → increased atmospheric methane.

3 a. The average American eats about 114 lbs. of beef in a year.

b. The United States population consumed 28,500 million lbs. of beef in 1990.

c. The beef consumed in the United States in 1990 put 9,500 million lbs of methane into the atmosphere.

4. As the earth warms, polar regions will warm, releasing methane trapped in the frozen ground.

FOR SEA—Institute of Marine Science ©2000 J. A. Kolb

5. Sources of methane:

Wetlands and swamps have been both increasing and decreasing. Cultivated wetlands are increasing for production of crops like rice and cranberries. Wild wetlands are decreasing as the land is drained for other purposes.

Cattle have increased due to increased demand for beef products around the world.

Burning of tropical rain forests and tropical grasslands have increased to provide more land for agriculture and grazing of cattle.

Mining and drilling for natural gas have increased due to demand for raw materials and fuel.

Human-made landfills and dumps increased as growing population creates an increasing amount of waste.

Termites and other insects have increased from deforestation. (Eventually termites may decline as wood debris is cleared from land)

Oceans are not increasing or decreasing.

Lakes have increased through damming of rivers for hydroelectricity and flood control.

Arctic tundra is neither increasing nor decreasing at present, but might decrease if polar regions are affected by global warming.

6 a. Both population and atmospheric methane are increasing.

b. Human population probably is causing the increase in methane production.

c. Both will be extremely high, perhaps off the scale of students' graphs.

d. Current trends might be changed by stabilizing population growth and reducing activities which cause methane production, such as items listed in question #5.

FOR SEA—Institute of Marine Science ©2000 J. A. Kolb

Looking For Another Greenhouse Gas: Methane

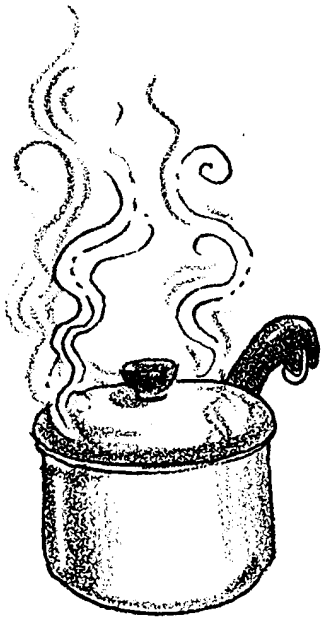

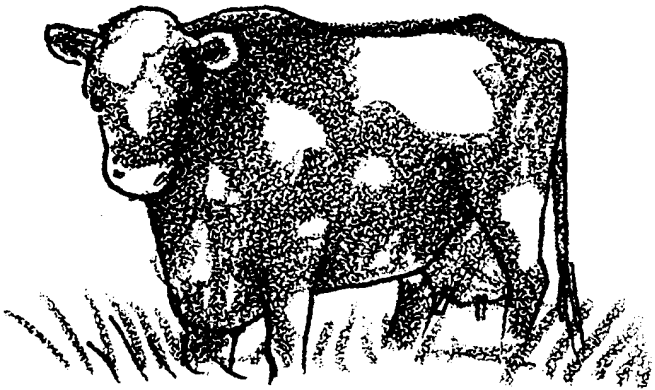

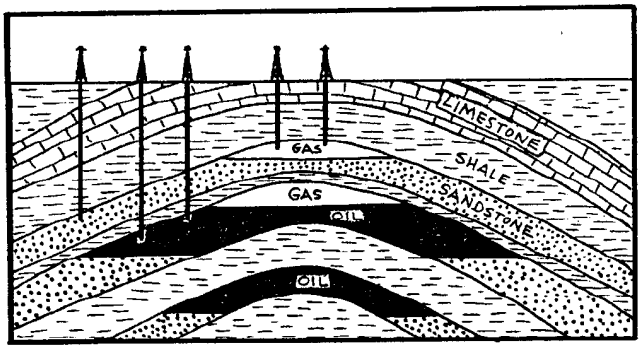

1. The natural gas that we burn in our homes for heating and cooking is about 90% methane. It has been released by drilling into trapped underground pockets of the gas.

   a. How might gas escape in the process of drilling, transportation or as it is being used?

   b. Where does escaped gas go?

Micro-organisms capable of digesting wood live in the guts of termites. One of their waste products is methane. As deforestation continues around the world, the supply of rotting wood has increased. This abundant food source has expanded the termite population, increasing their release of methane to the atmosphere.

FOR SEA—Institute of Marine Science ©2000 J. A. Kolb

2. Use the following statements to draw a flow chart diagram which shows how they are related through cause and effect. (Hint: First put them in order.)

Increased atmospheric methane

Increased termite population

Increased human population

Deforestation

Need for agricultural land area

Wood-digesting microorganisms

Broken wood, dead roots

Methane as a digestive waste

Cattle, goats and sheep emit methane as they digest grass and other fibrous plants. Each head of American beef cattle belches out about a third of a pound of methane per pound of beef it yields. (If you add in the carbon released from fuels burned in animal farming, every pound of steak has the same greenhouse-warming effect as a 25 mile drive in a typical American car!)

3a. The average American eats about 2.2 lbs. of beef every week. Multiply that by 52 to find out how much an average American eats in a year.

b. In 1990 the population of the United states was about 250 million. What was annual consumption of beef by the population of the United States in 1990?

c. If each pound of beef consumed puts 1/3 lb of methane into the atmosphere, how much methane was produced by the beef consumed in the year 1990?

FOR SEA—Institute of Marine Science ©2000 J. A. Kolb

The permafrost of tundra regions and polar ocean sediments contain vast quantities of methane trapped by frozen water molecules.

4. How might global warming affect this reservoir of methane?

5. Below is a list of places where methane is produced. The list is in order of highest to lowest in methane production. For each item on the list, state whether you think it has increased, decreased or remained unchanged as a result of human activities. Give a reason for each of your answers.

a. wetlands and swamps, including land irrigated to grow rice

b. cattle

c. burning of tropical rain forests and tropical grasslands

d. mining and drilling for natural gas

e. human-made landfills and dumps

f. termites and other insects

g. oceans

h. lakes

i. arctic tundra

6.

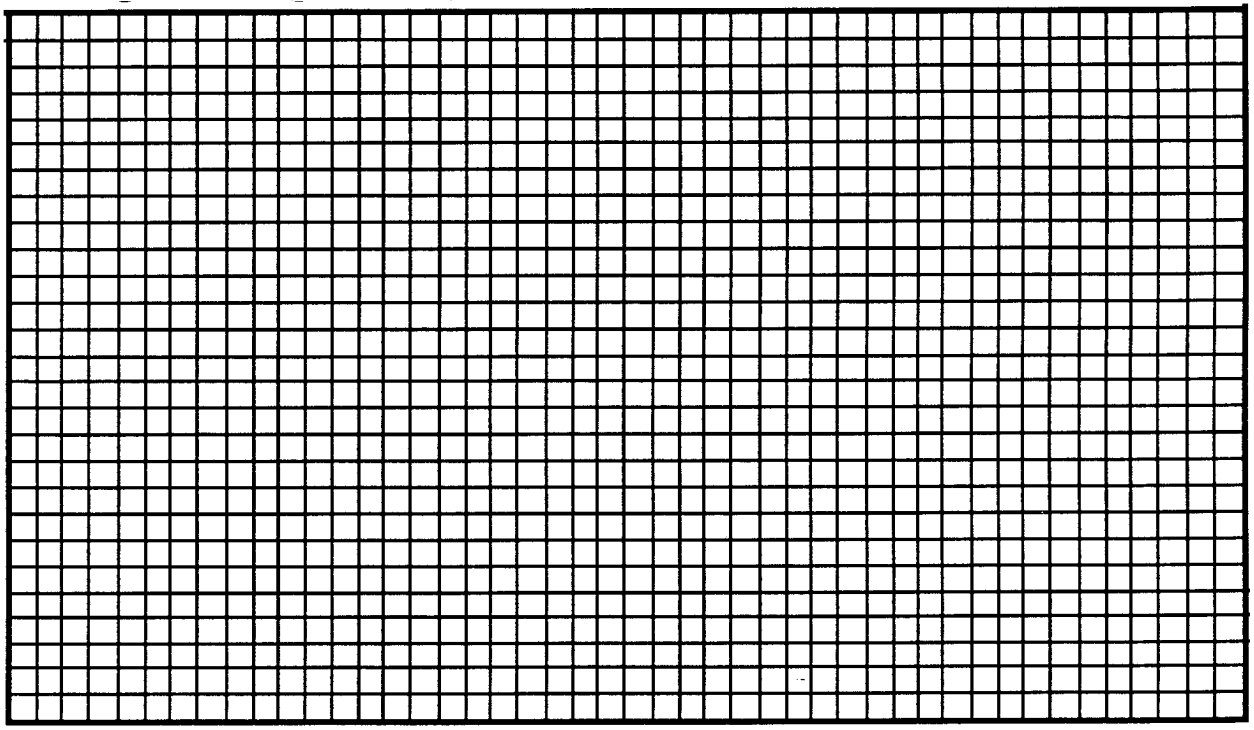

On graph paper, construct a chart with the years 1500-2000 A.D. listed along the horizontal axis, and Methane Concentration in the Atmosphere (ppm) written along the left vertical axis. Construct a right vertical axis showing

FOR SEA—Institute of Marine Science ©2000 J. A. Kolb

World Population (in billions).

Plot the data at right as two lines on your chart. Here's how:

a. graph Atmospheric Methane on the left side of the vertical (y) axis against the Year on the horizontal (x) axis.

b. Next, on the same graph, use the right side of the vertical (y) axis to plot World Population against the Year on the horizontal (x) axis.

Year (parts per million)	Atmospheric Methane (in billions)	World Population
1500	0.64	0.43
1590	0.66	0.53
1670	0.65	0.58
1750	0.70	0.76
1790	0.78	0.91
1820	0.76	1.05
1850	0.80	1.21
1870	0.84	1.36
1879	0.86	1.44
1915	0.95	1.80
1950	1.15	2.52
1970	1.30	3.70
1979	1.54	4.37
1983	1.60	4.69
1984	1.63	4.77
1986	1.65	4.94
1988	1.68	5.11

Questions:

a. Looking at the graph, what can you say about how the two lines have changed over time?

b. What relationship between the population and methane production does this graph suggest?

c. If present trends continue, where will world population and methane production be on your graph in the year 2050?

d. What might change present trends?

FOR SEA—Institute of Marine Science ©2000 J. A. Kolb

Looking For Another Greenhouse Gas: Methane

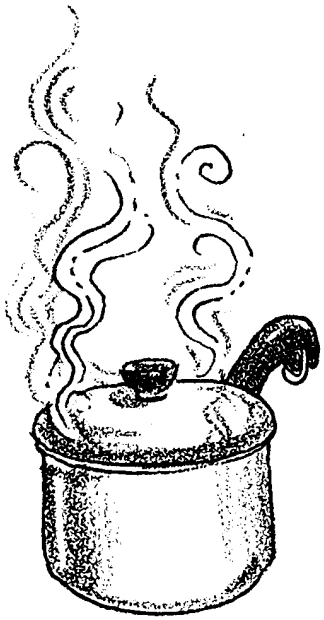

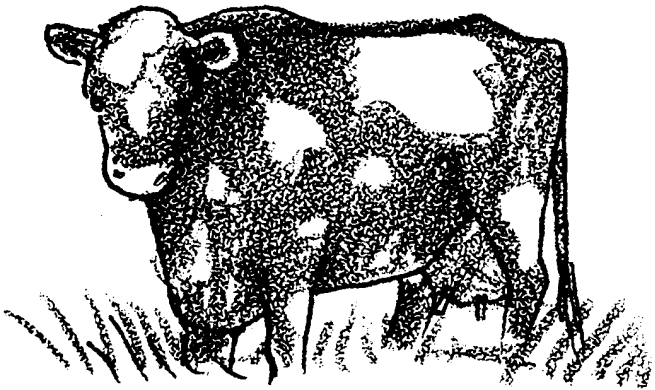

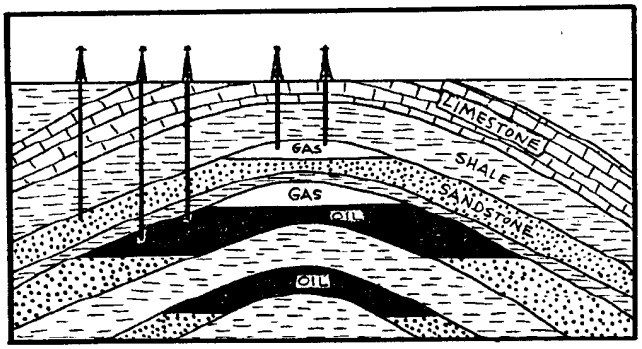

1. The natural gas that we burn in our homes for heating and cooking is about 90% methane. It has been released by drilling into trapped underground pockets of the gas.

   a. How might gas escape in the process of drilling, transportation or as it is being used?

   b. Where does escaped gas go?

Micro-organisms capable of digesting wood live in the guts of termites. One of their waste products is methane. As deforestation continues around the world, the supply of rotting wood has increased. This abundant food source has expanded the termite population, increasing their release of methane to the atmosphere.

FOR SEA—Institute of Marine Science ©2000 J. A. Kolb

2. Use the following statements to draw a flow chart diagram which shows how they are related through cause and effect. (Hint: First put them in order.)

Increased atmospheric methane

Increased termite population

Increased human population

Deforestation

Need for agricultural land area

Wood-digesting microorganisms

Broken wood, dead roots

Methane as a digestive waste

Cattle, goats and sheep emit methane as they digest grass and other fibrous plants. Each head of American beef cattle belches out about a third of a pound of methane per pound of beef it yields. (If you add in the carbon released from fuels burned in animal farming, every pound of steak has the same greenhouse-warming effect as a 25 mile drive in a typical American car!)

3a. The average American eats about 2.2 lbs. of beef every week. Multiply that by 52 to find out how much an average American eats in a year.

b. In 1990 the population of the United states was about 250 million. What was annual consumption of beef by the population of the United States in 1990?

c. If each pound of beef consumed puts 1/3 lb of methane into the atmosphere, how much methane was produced by the beef consumed in the year 1990?

FOR SEA—Institute of Marine Science ©2000 J. A. Kolb

The permafrost of tundra regions and polar ocean sediments contain vast quantities of methane trapped by frozen water molecules.

4. How might global warming affect this reservoir of methane?

5. Below is a list of places where methane is produced. The list is in order of highest to lowest in methane production. For each item on the list, state whether you think it has increased, decreased or remained unchanged as a result of human activities. Give a reason for each of your answers.

a. wetlands and swamps, including land irrigated to grow rice

b. cattle

c. burning of tropical rain forests and tropical grasslands

d. mining and drilling for natural gas

e. human-made landfills and dumps

f. termites and other insects

g. oceans

h. lakes

i. arctic tundra

6.

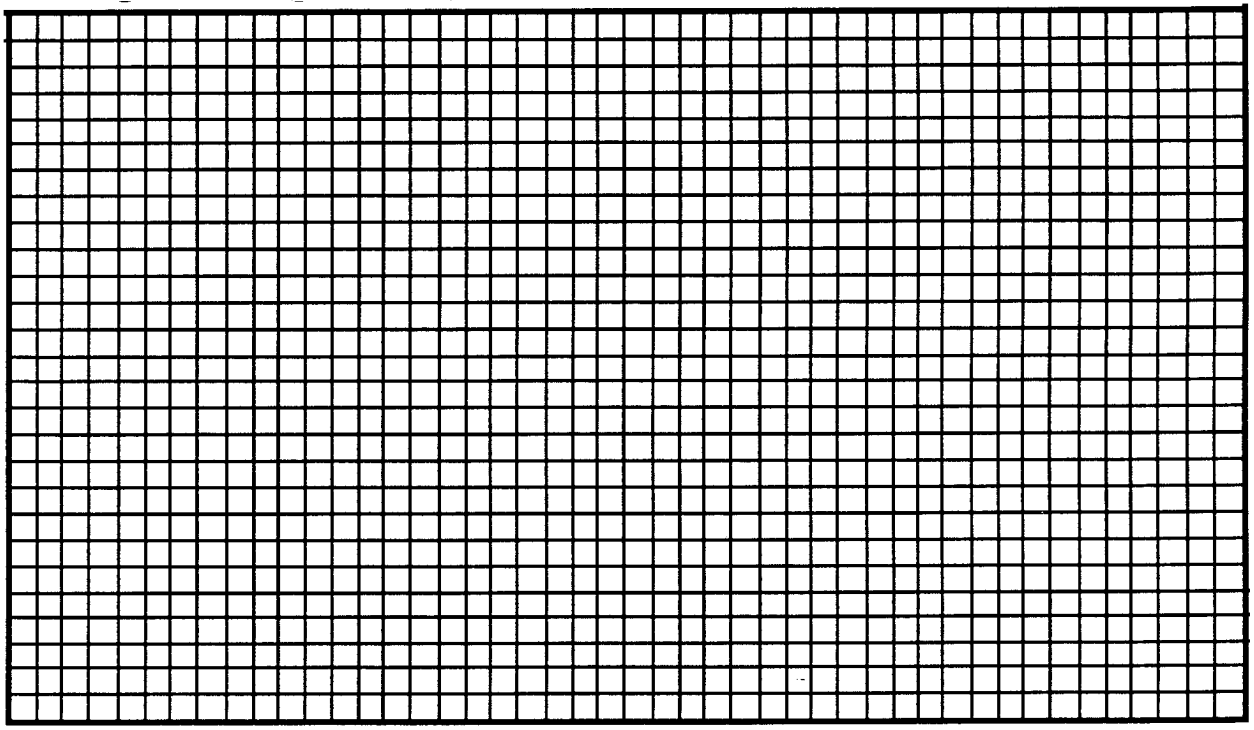

On graph paper, construct a chart with the years 1500-2000 A.D. listed along the horizontal axis, and Methane Concentration in the Atmosphere (ppm) written along the left vertical axis. Construct a right vertical axis showing

World Population (in billions).

Plot the data at right as two lines on your chart. Here's how:

a. graph Atmospheric Methane on the left side of the vertical (y) axis against the Year on the horizontal (x) axis.

b. Next, on the same graph, use the right side of the vertical (y) axis to plot World Population against the Year on the horizontal (x) axis.

Year (parts per million)	Atmospheric Methane (in billions)	World Population
1500	0.64	0.43
1590	0.66	0.53
1670	0.65	0.58
1750	0.70	0.76
1790	0.78	0.91
1820	0.76	1.05
1850	0.80	1.21
1870	0.84	1.36
1879	0.86	1.44
1915	0.95	1.80
1950	1.15	2.52
1970	1.30	3.70
1979	1.54	4.37
1983	1.60	4.69
1984	1.63	4.77
1986	1.65	4.94
1988	1.68	5.11

FOR SEA—Institute of Marine Science ©2000 J. A. Kolb

Questions:

a. Looking at the graph, what can you say about how the two lines have changed over time?

b. What relationship between the population and methane production does this graph suggest?

c. If present trends continue, where will world population and methane production be on your graph in the year 2050?

d. What might change present trends?

FOR SEA—Institute of Marine Science ©2000 J. A. Kolb